Where are there less?

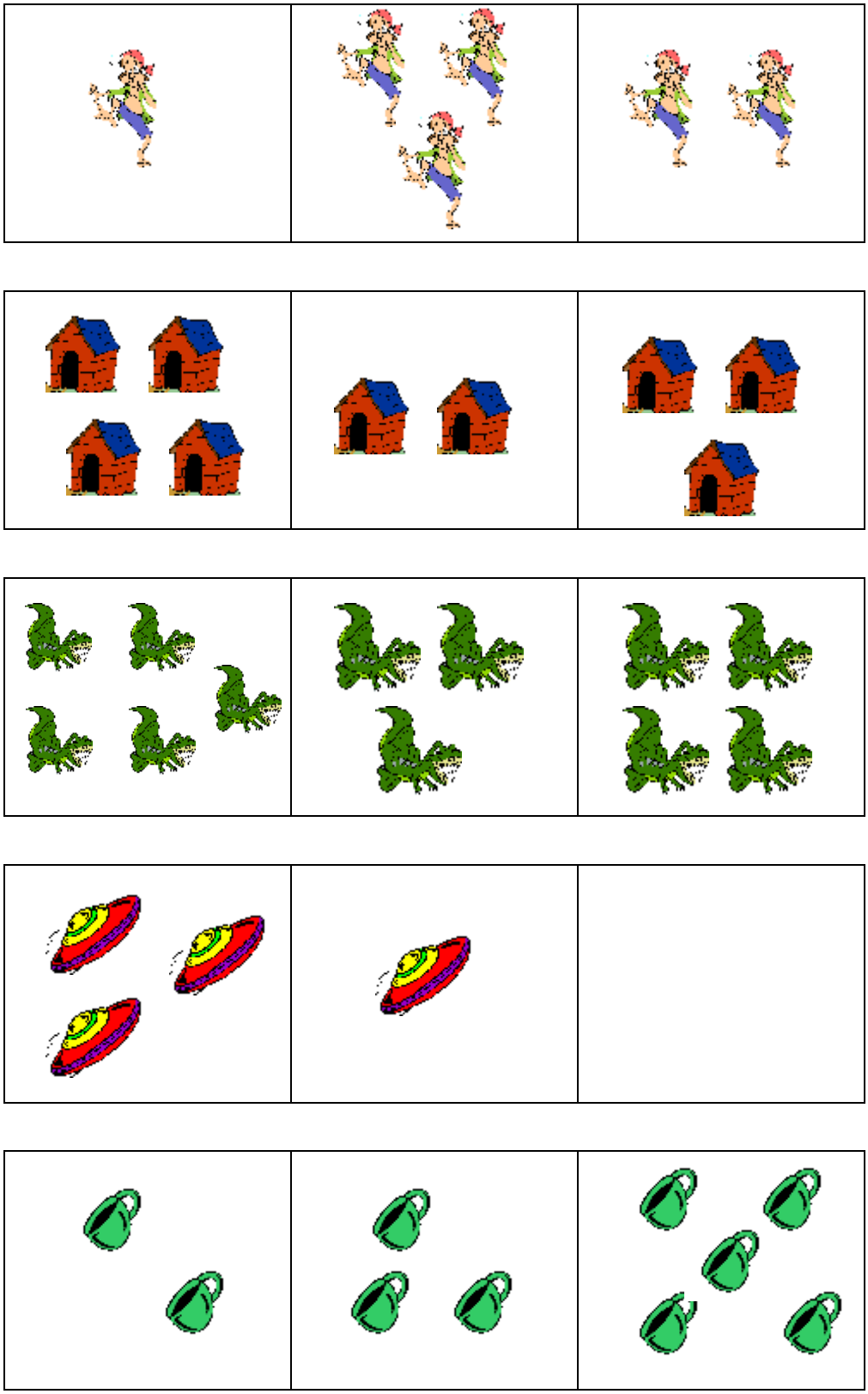

Circle the group that has the least objects.

© Copyright 2007 www.activities-for-kids.net

Where are there less?

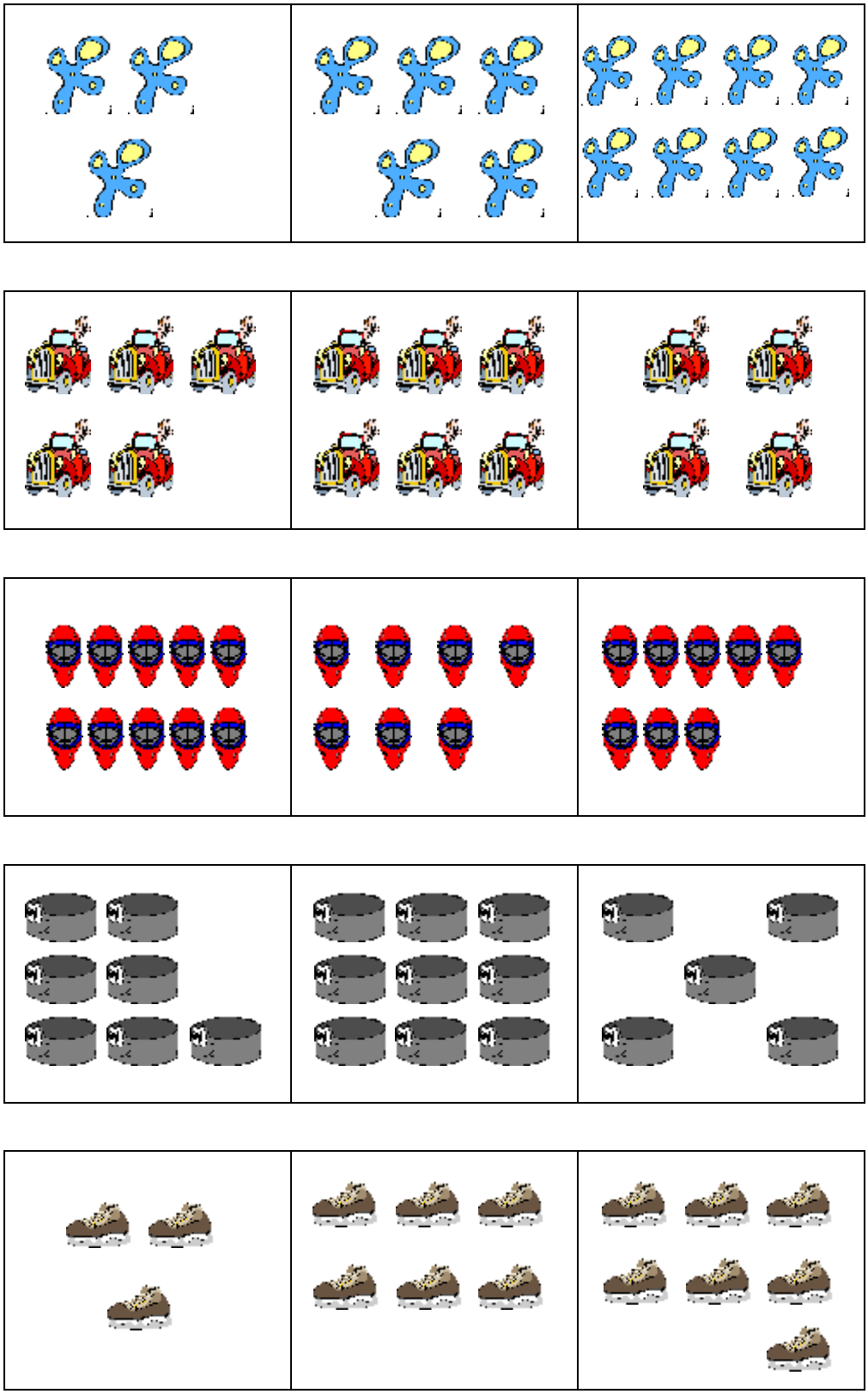

Circle the group that has the least objects.

© Copyright 2007 www.activities-for-kids.net