# Where are there less?

Circle the lowest number in each group.

| | | |
|---|---|---|
| 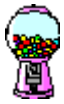 1 | 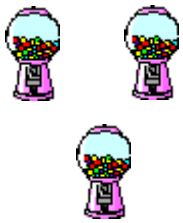 3 | 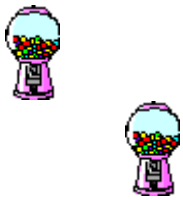 2 |
| 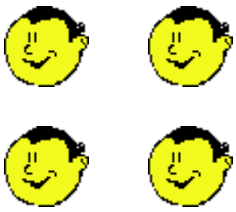 4 | 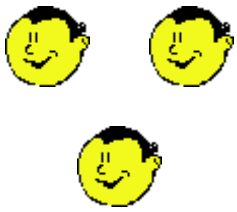 3 | 0 |
| 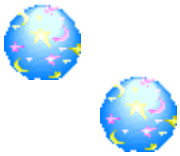 2 | 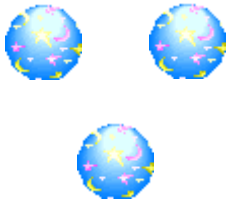 3 | 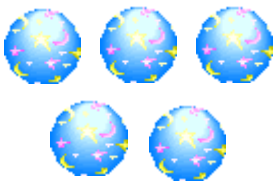 5 |

© Copyright 2007 www.activities-for-kids.net

# Where are there less?

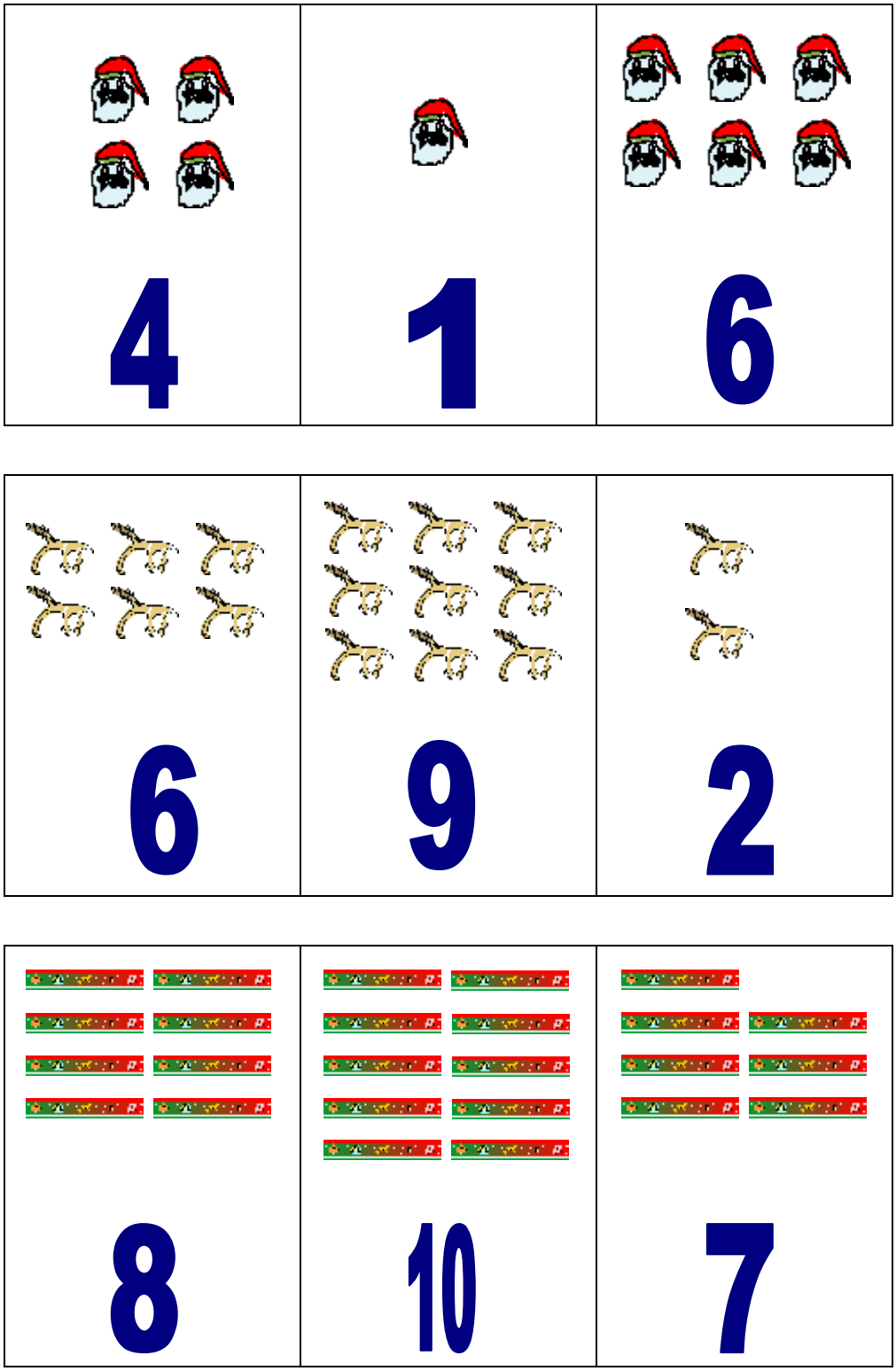


© Copyright 2007 www.activities-for-kids.net