Where are there less?

Circle the lowest number in each group.

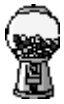 1	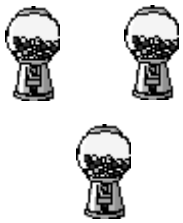 3	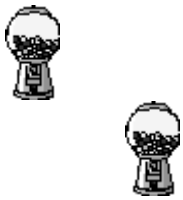 2
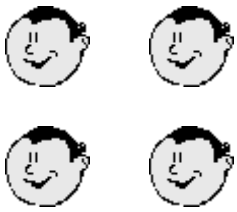 4	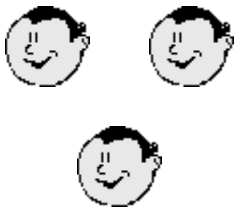 3	0
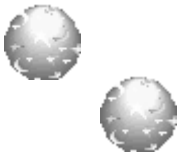 2	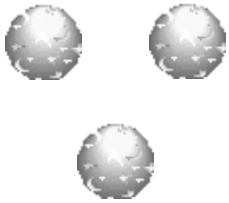 3	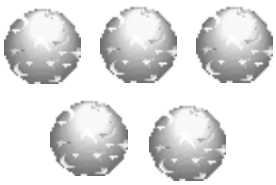 5

© Copyright 2007 www.activities-for-kids.net

Where are there less?

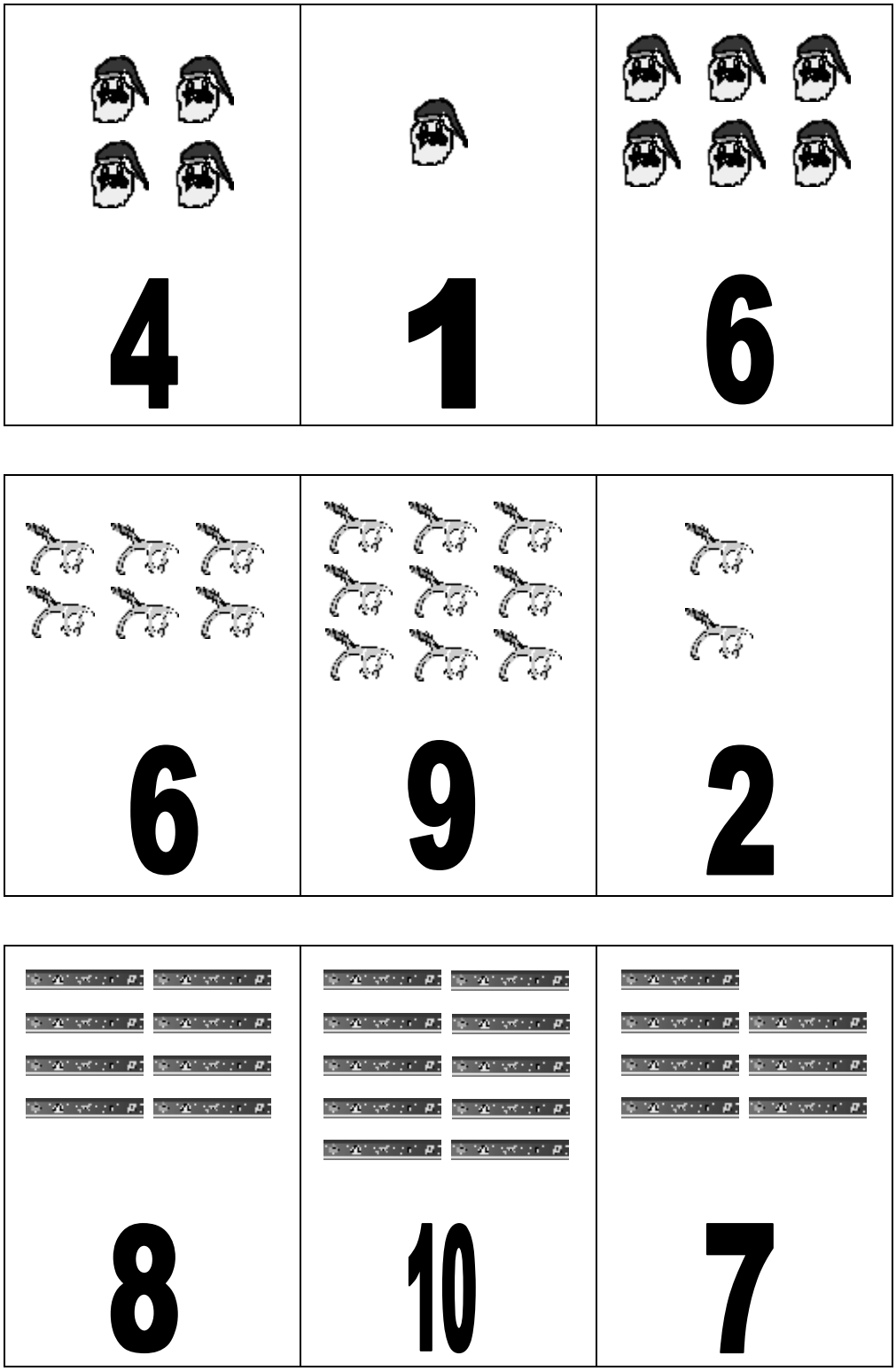

© Copyright 2007 www.activities-for-kids.net