Where are there more?

Circle the highest number in each group.

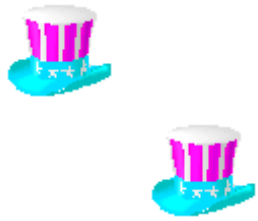 2	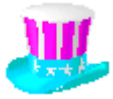 1	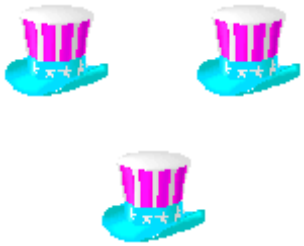 3
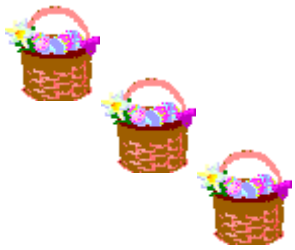 3	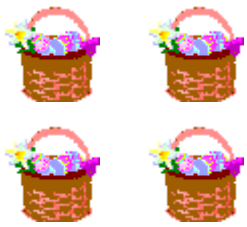 4	0
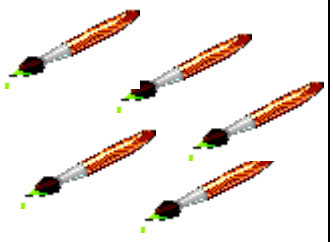 5	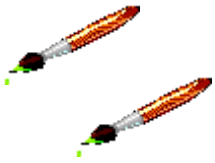 2	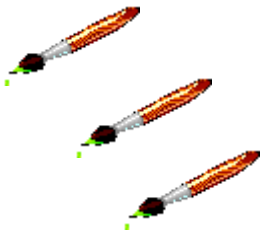 3

© Copyright 2007 www.activities-for-kids.net

Where are there more?

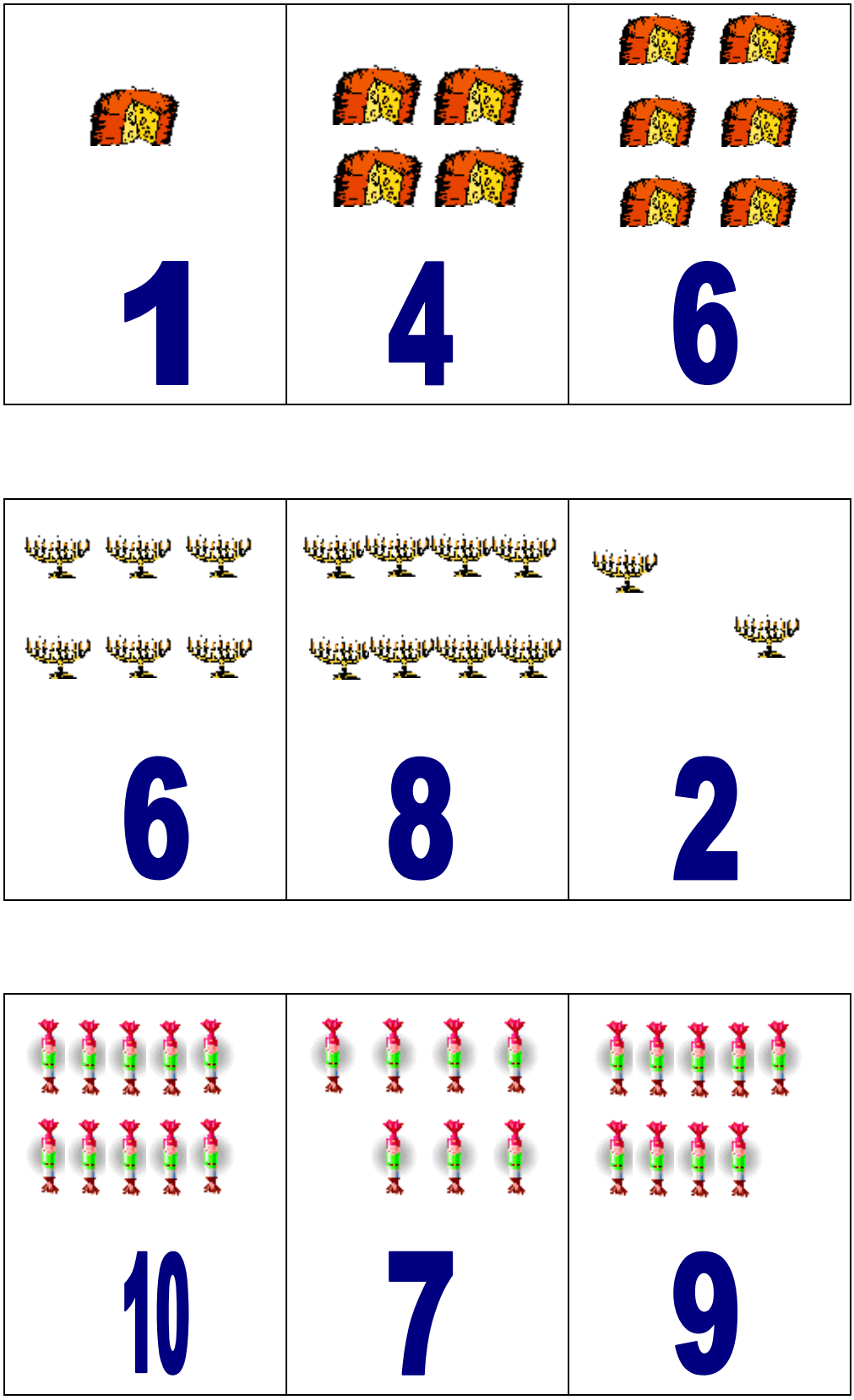

© Copyright 2007 www.activities-for-kids.net