Where are there more?

Circle the highest number in each group.

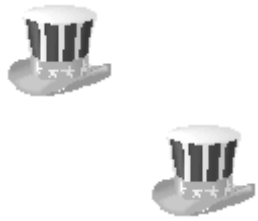	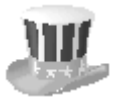	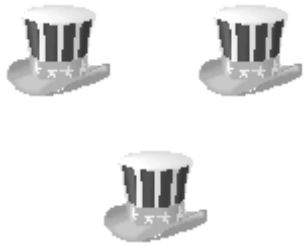
2	1	3

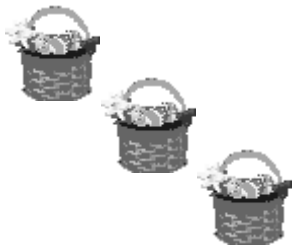	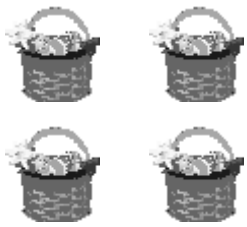	
3	4	0

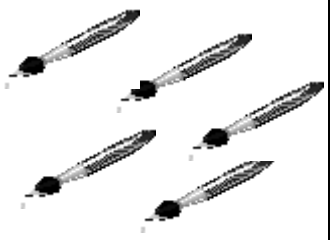	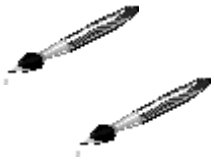	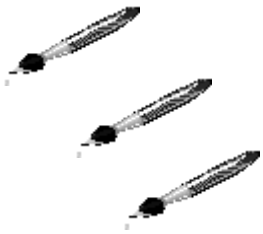
5	2	3

© Copyright 2007 www.activities-for-kids.net

Where are there more?

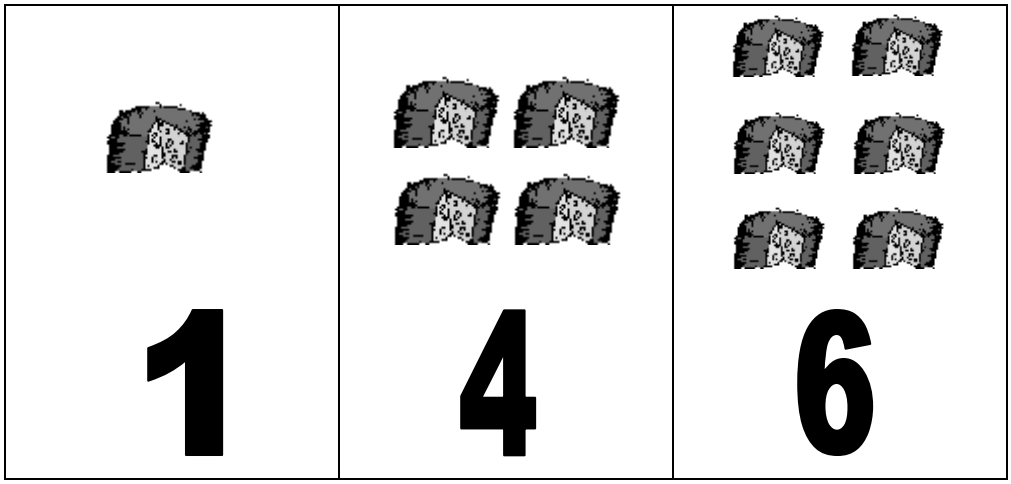

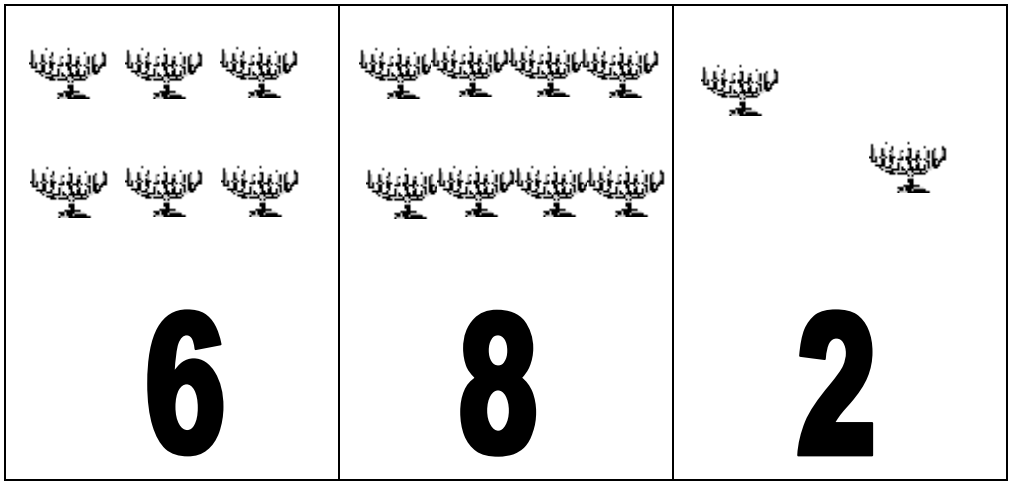

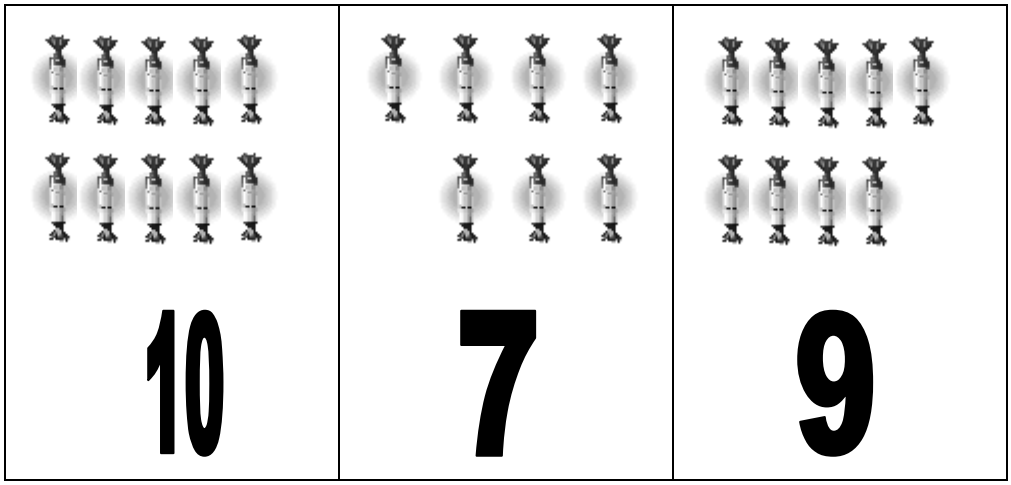

© Copyright 2007 www.activities-for-kids.net